PHYSICS 121 | Tutorial #5 – quiz | Name: _____

February 28, 2020 | Student Number: _____

(2pts) **1.**

The top graph shows the electric potential as a function of x. On the axes below the graph, draw the graph of E_x versus x in this same region of space. Add an appropriate scale on the vertical axis.

a.

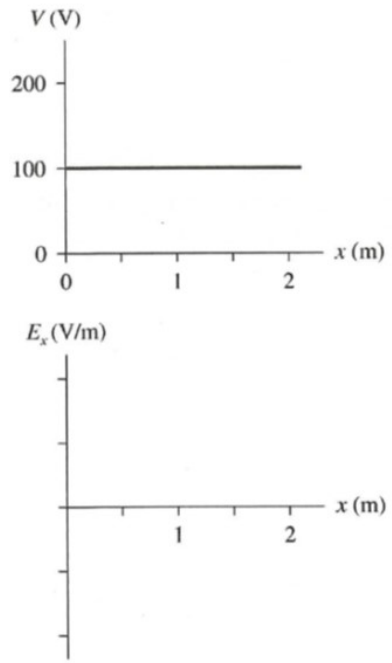

b.

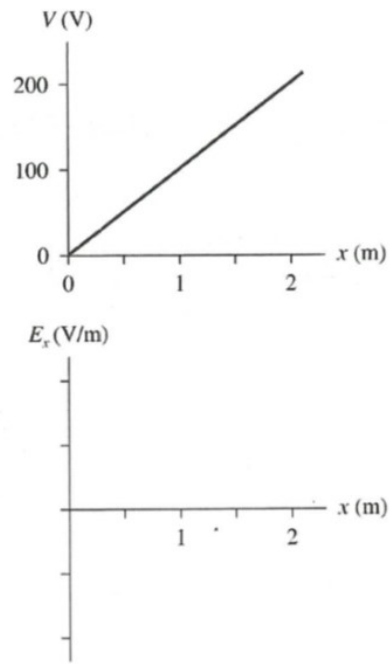

2 pts